Name: _____ Score /36

Stage 1 Maths: Place Value

Find the number and complete the following

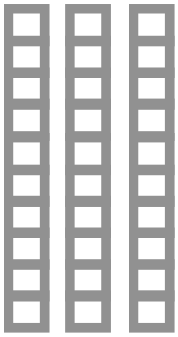

= .....

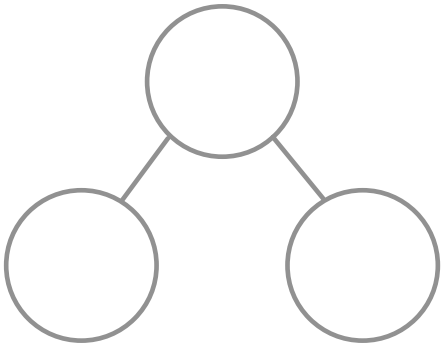

Tens	Ones

Expand the number:

___ + ___ = ___

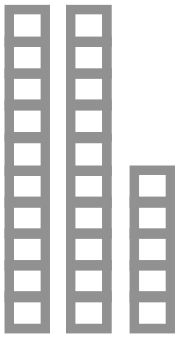

= .....

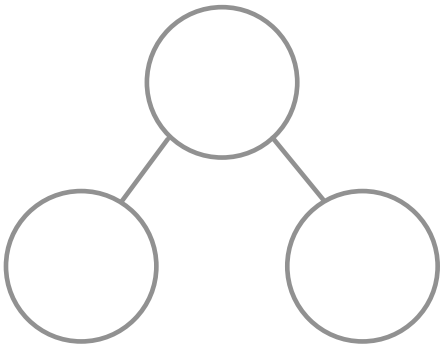

Tens	Ones

Expand the number:

___ + ___ = ___

Name: _____

Stage 1 Maths: Place Value

Find the number and complete the following

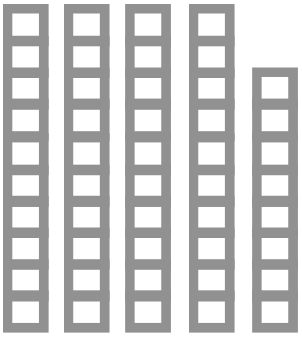

= .....

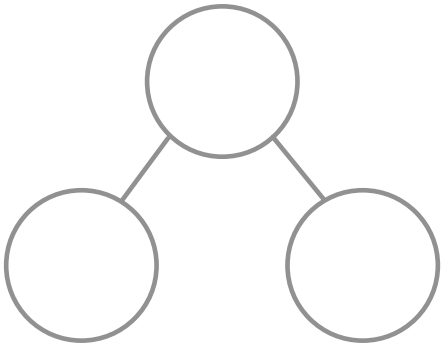

Tens	Ones

Expand the number:

____ + ____ = ____

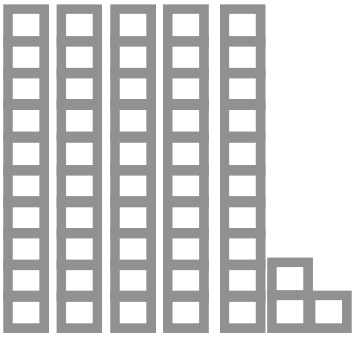

= .....

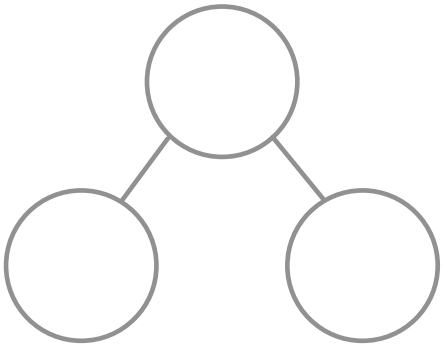

Tens	Ones

Expand the number:

____ + ____ = ____